Exemplo 1

Tito quer andar dois quadrantes para cima, vamos utilizar quais comandos?

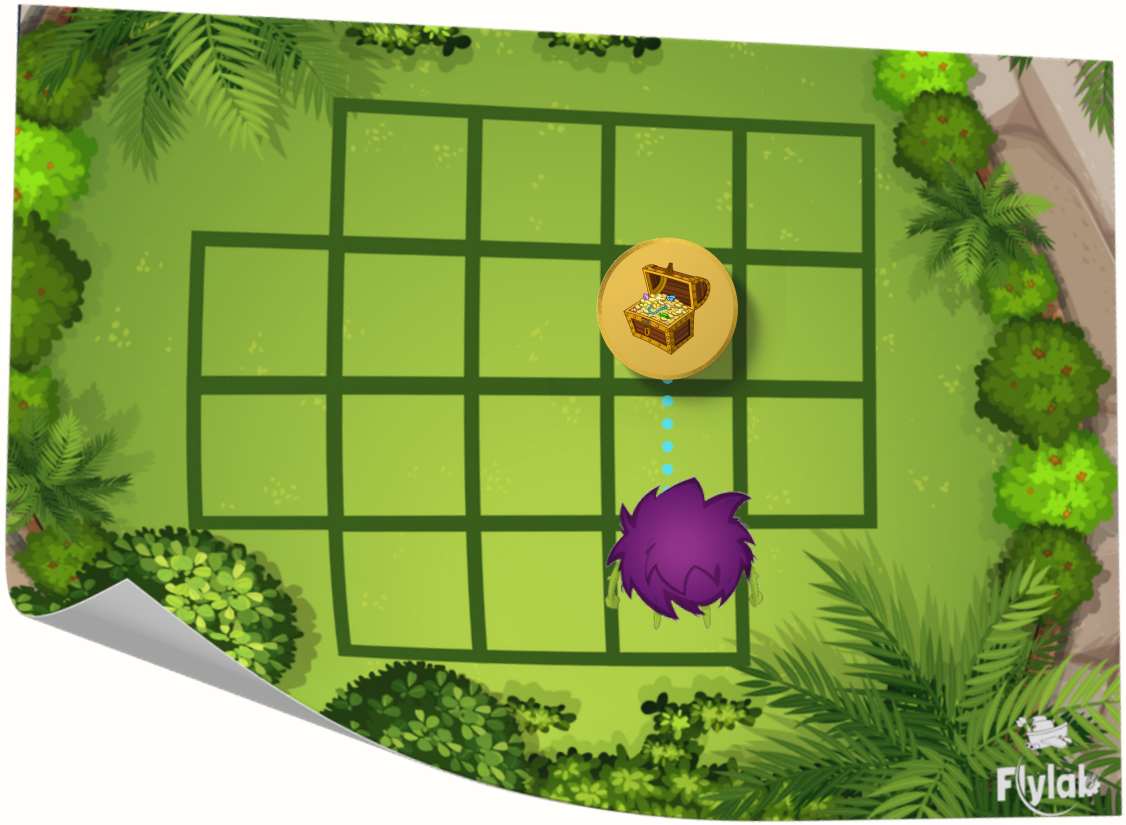

PASSO 1

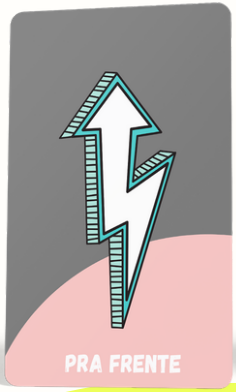

PASSO 2

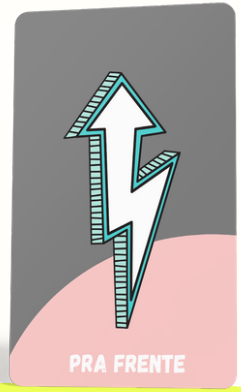

Exemplo 2

Tito quer andar dois quadrantes para cima, virar à esquerda e andar mais um quadrante.. Será que fica difícil?

PASSO 1

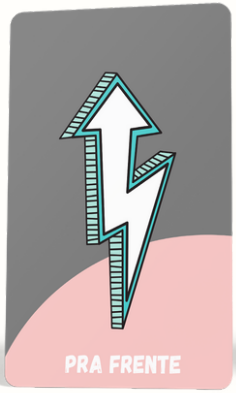

PASSO 2

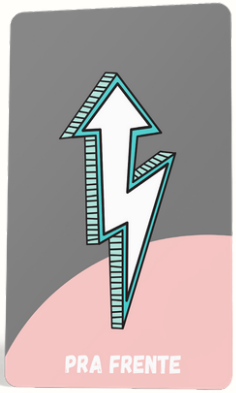

PASSO 3

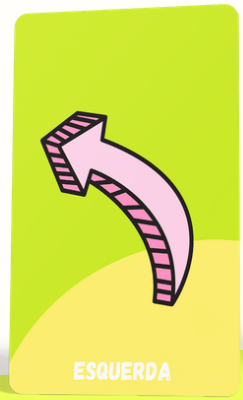

PASSO 4

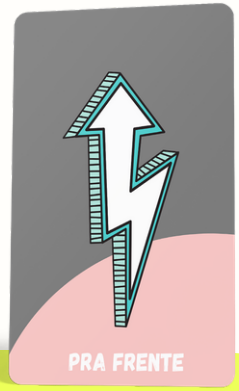

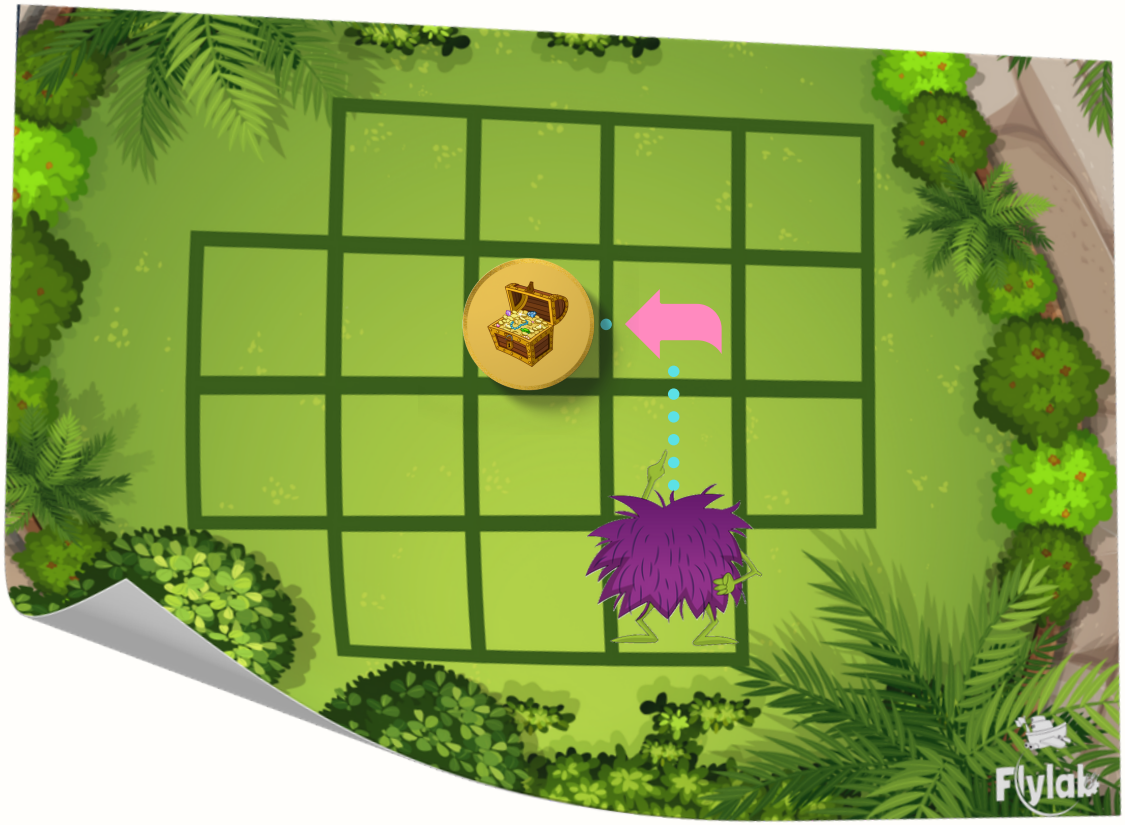

Exemplo 3

Tito quer andar dois quadrantes para cima, virar à esquerda, andar mais um dois quadrantes, e virar à direita..

COMO SERÁ?

PASSO 1

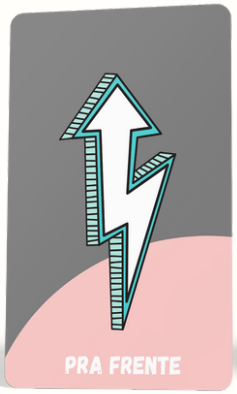

PASSO 2

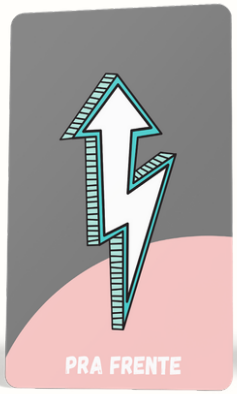

PASSO 3

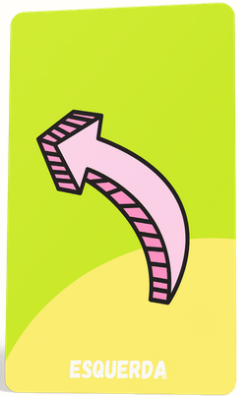

PASSO 4

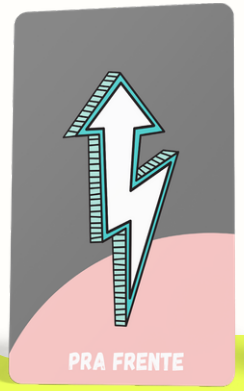

PASSO 5

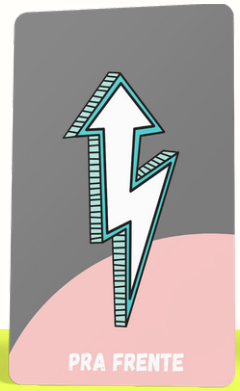

PASSO 6

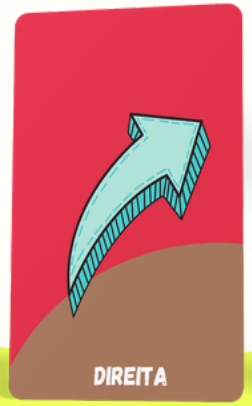

PASSO 7

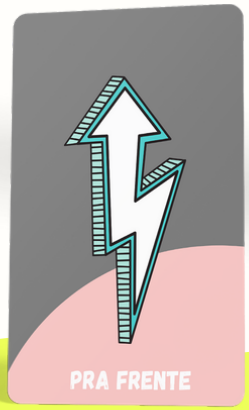

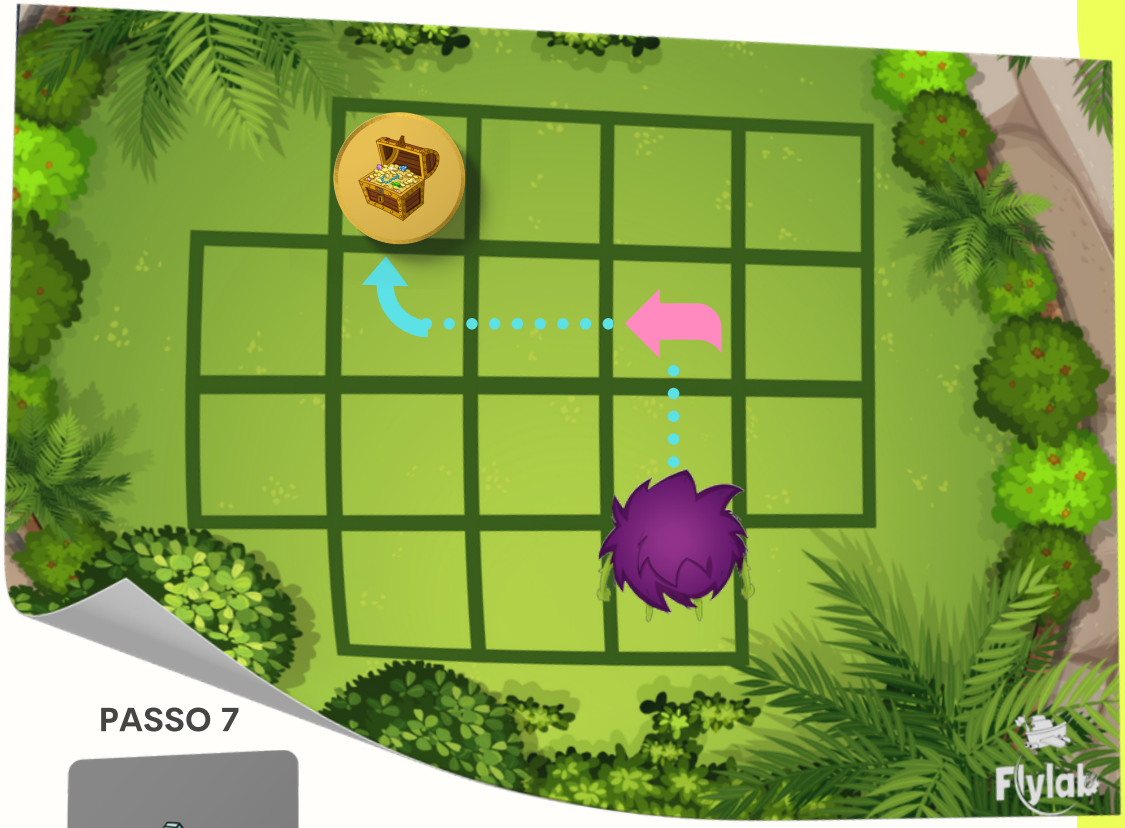

AO FINAL, PARA ONDE TITO ESTÁ OLHANDO AGORA?

Exemplo 4

Tito estava feliz indo em direção ao tesouro, mas agora tem um tronco de árvore no seu caminho.
Como podemos chegar atá lá?

PASSO 1

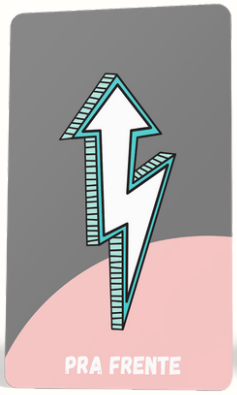

PASSO 2

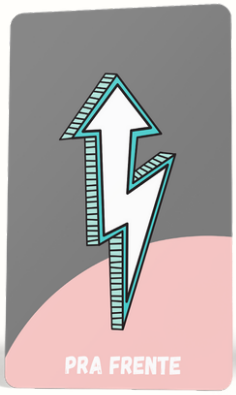

PASSO 3

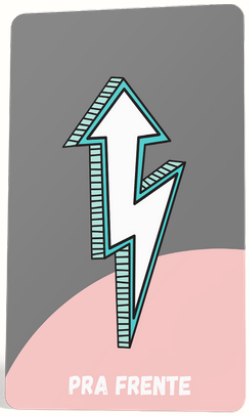

PASSO 4

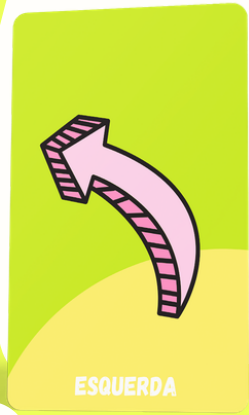

PASSO 5

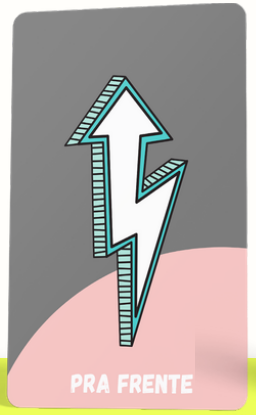

PASSO 6

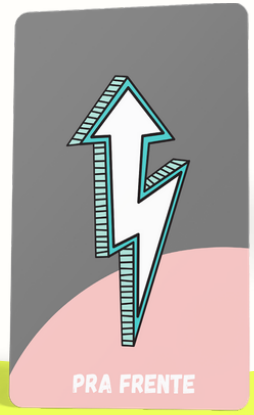

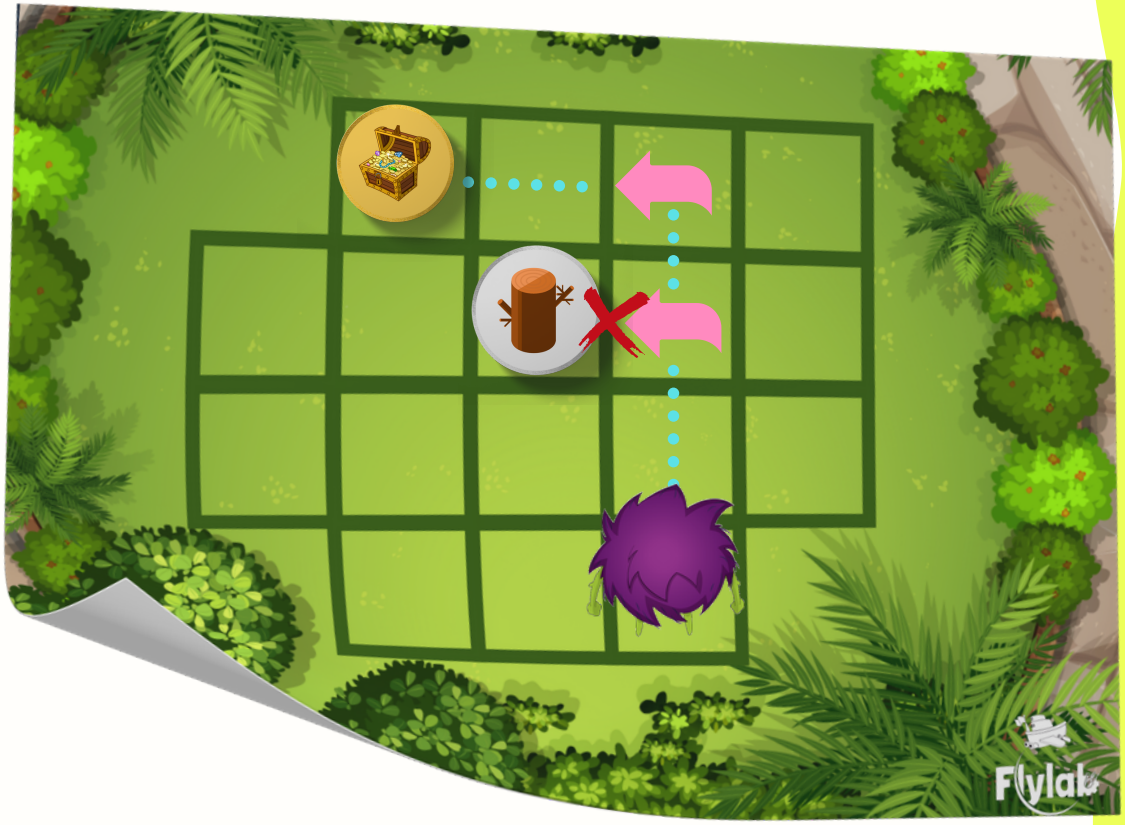